Water Content

ANSWER KEY

	% Water
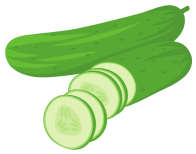	96
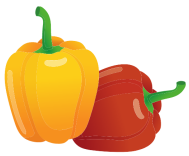	92
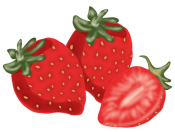	91
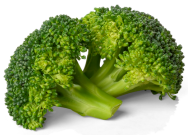	90
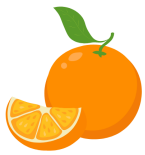	87
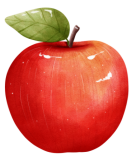	84

	% Water
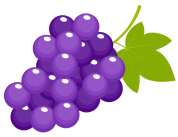	81
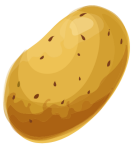	79
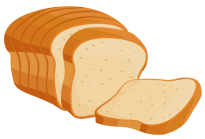	36
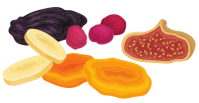	31
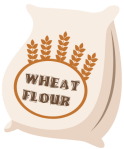	11
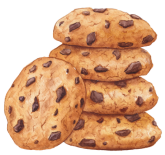	6

Organise and represent information in numerical order using percentages.

©LearnFromPlay | LearnFromPlay.com

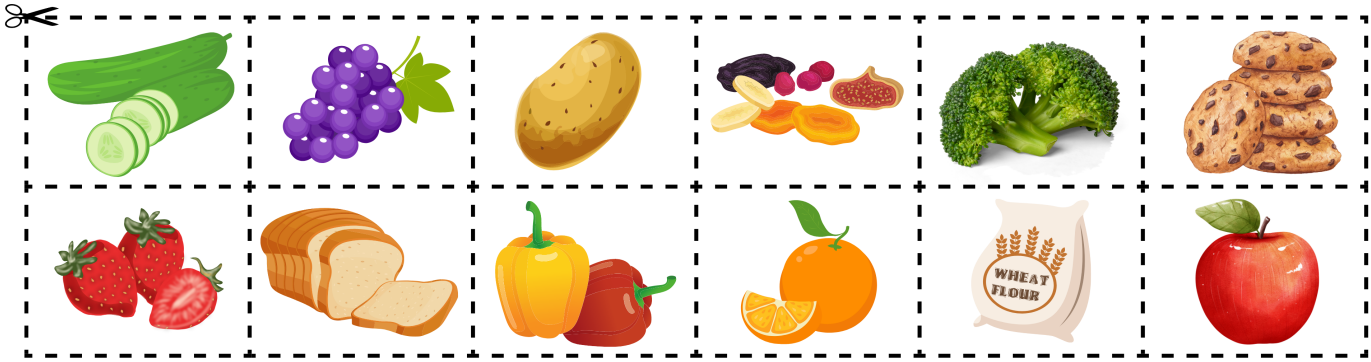