Pattern Maths

Continue each pattern below

1. 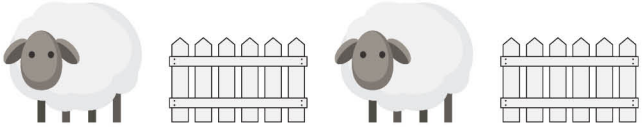 _____ _____ _____ _____

2. 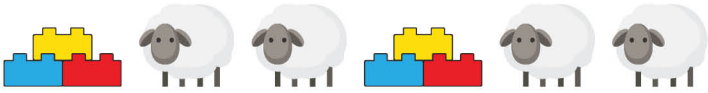 _____ _____ _____ _____

3. 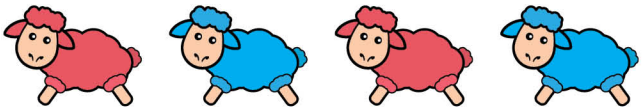 _____ _____ _____ _____

4. 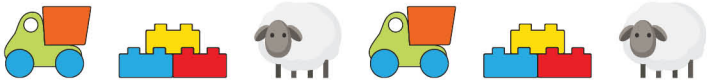 _____ _____ _____ _____

5. 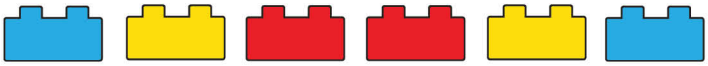 _____ _____ _____ _____

6. 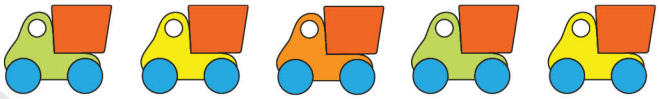 _____ _____ _____ _____

www.learnfromplay.com