STRIPES

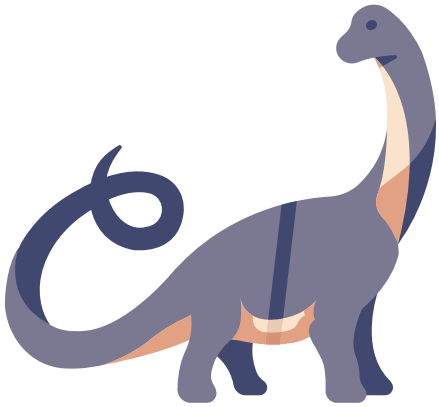

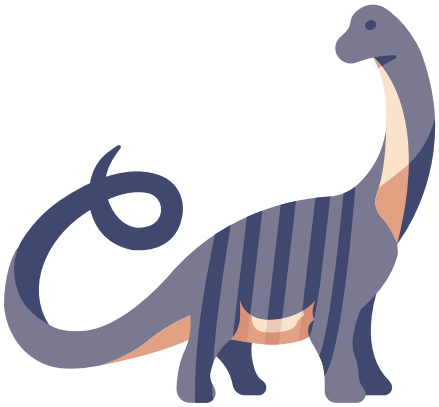

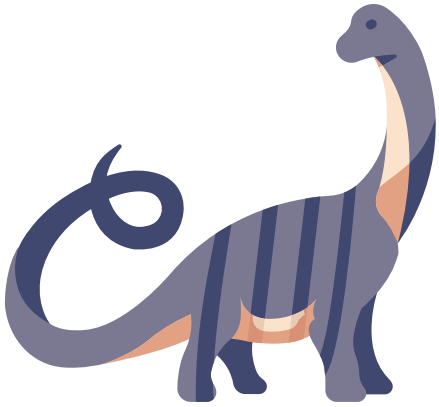

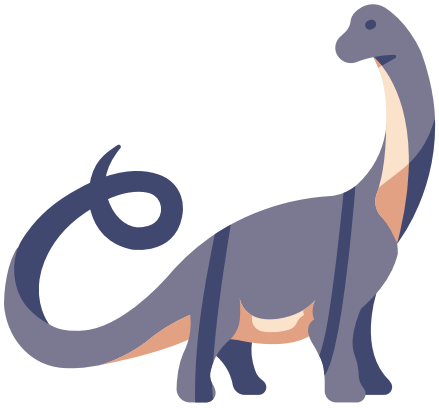

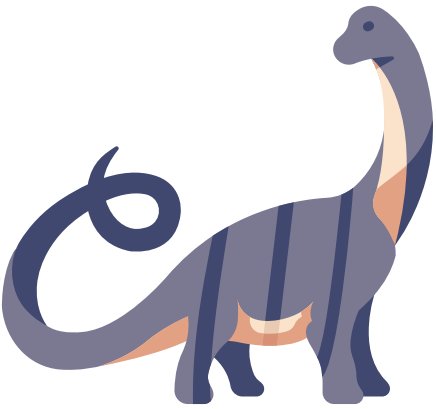

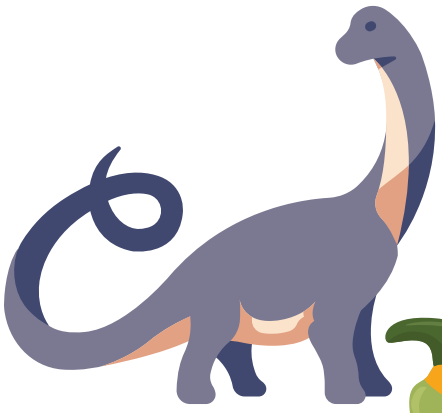

Can you count the stripes on each dinosaur?

0 1 2 3 4 5

EYLF: 4.2.2 – Learners begin to use mathematical ideas and concepts.

© LearnFromPlay | LearnFromPlay.com